1 ТАРАУ

1000-ға дейінгі сандар

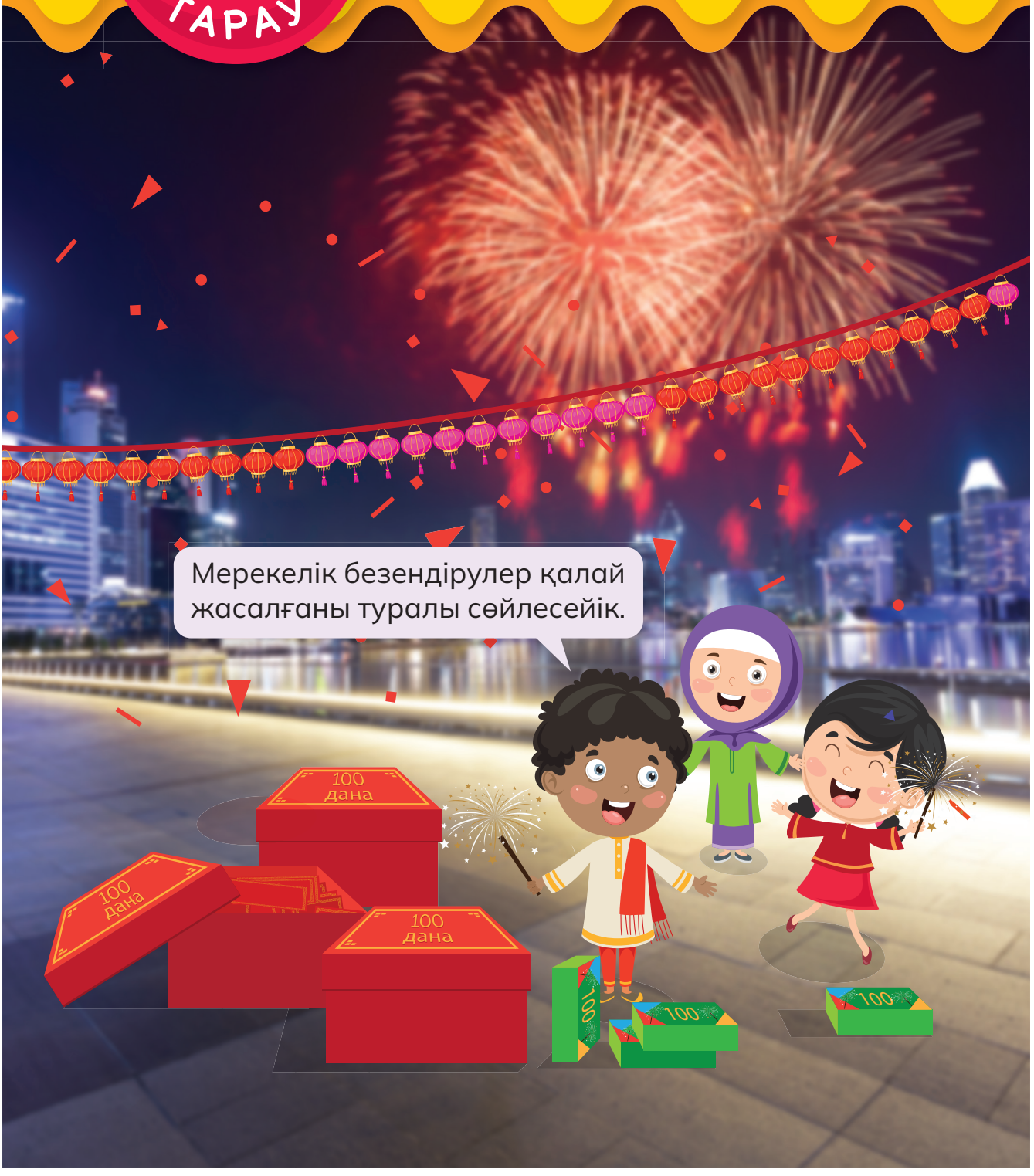

1 Сабақ 1000-ға дейін жүздікпен санау

Кіріспе тапсырма

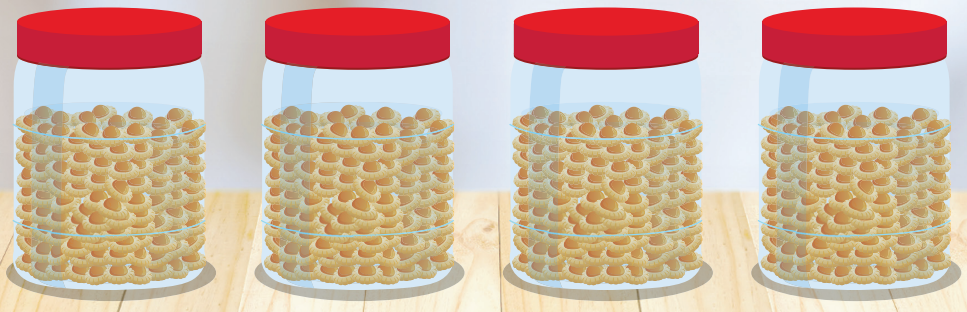

Ананас торттарының санын есепте.

Есепті тексеру жолдарын ойластыр.

Достарымыздың ойы

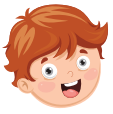

жолы

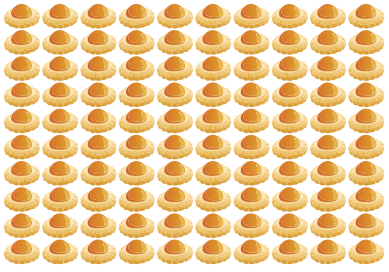

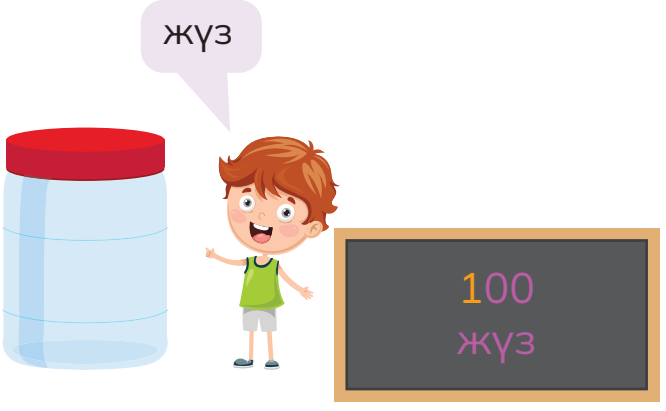

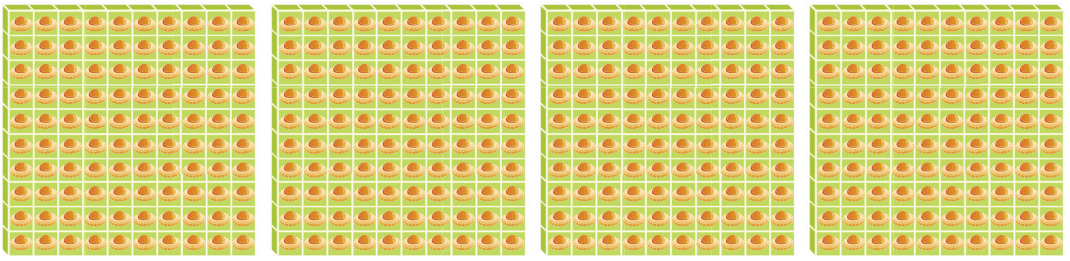

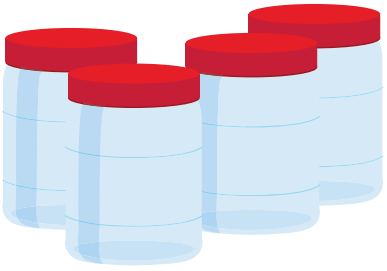

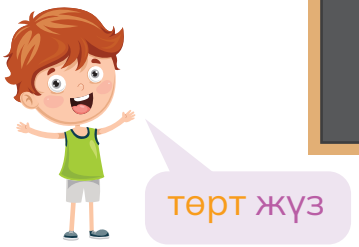

400
төрт жүз

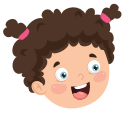

жолы

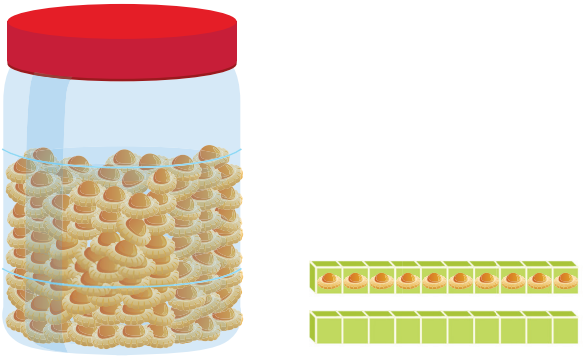

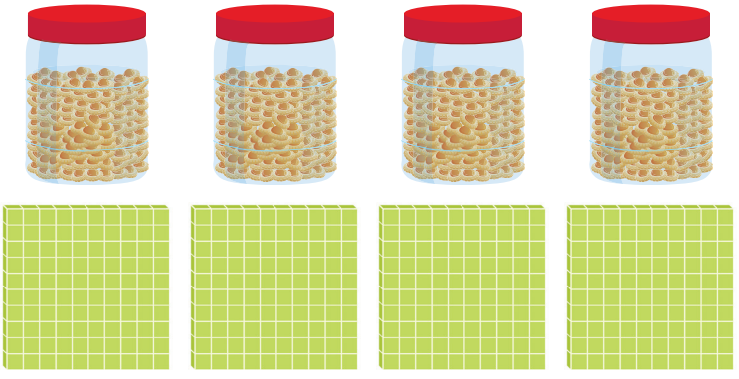

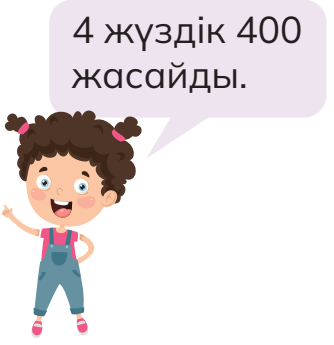

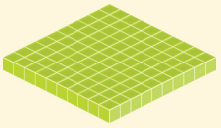

400
төрт жүз

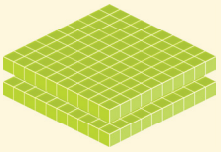

100
жүз

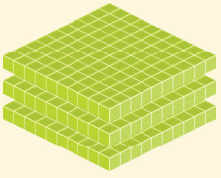

200
екі жүз

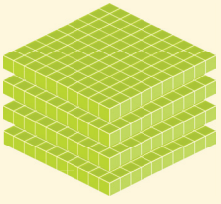

300
үш жүз

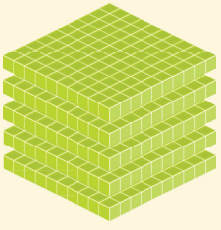

400
төрт жүз

500
бес жүз

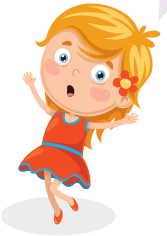

Цифрмен және жазбаша.

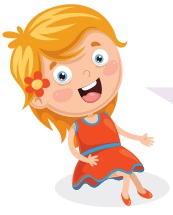

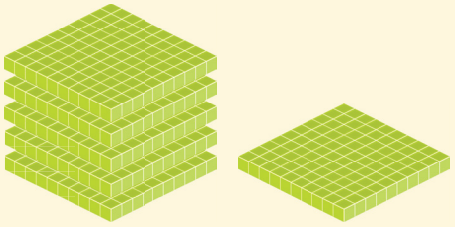

Неше жүздік бар?

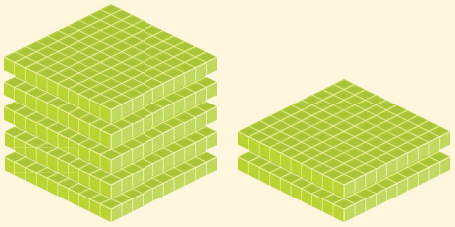

600
алты жүз

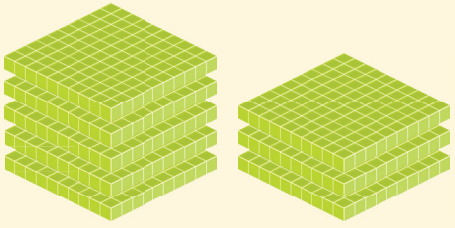

700
жеті жүз

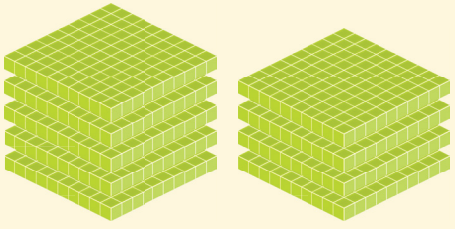

800
сегіз жүз

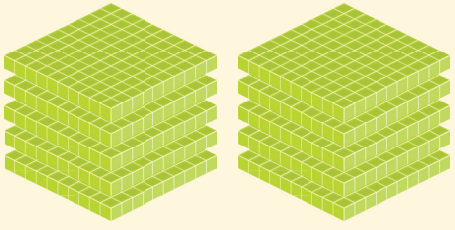

900
тоғыз жүз

1000
мың

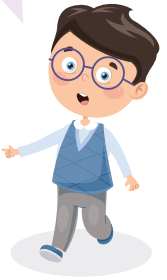

1000-ға дейін сана
100, 200, 300, ...

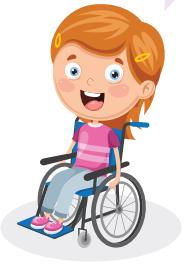

1 мың неше жүзден тұрады?